PREP Notes, Ledger Lines & The Grand Staff

1. Write a note in every space and name each note.

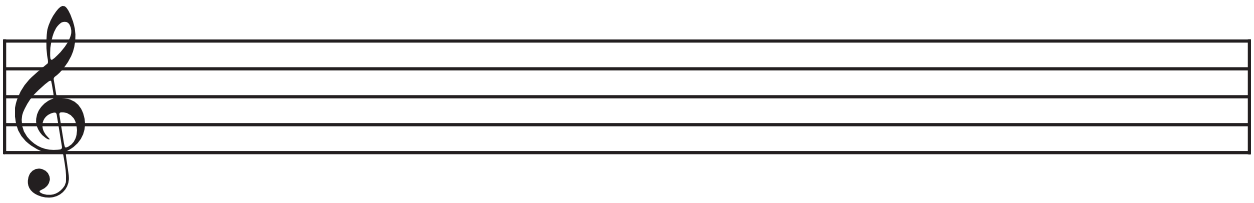

_____ _____ _____ _____

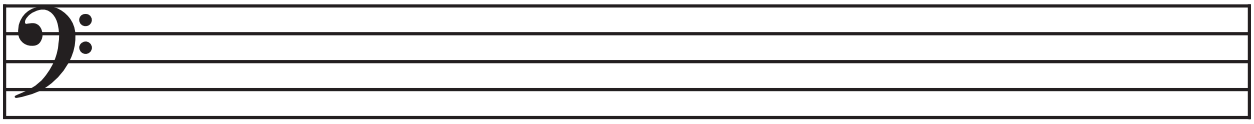

_____ _____ _____ _____

2. Write a note on every line and name each note.

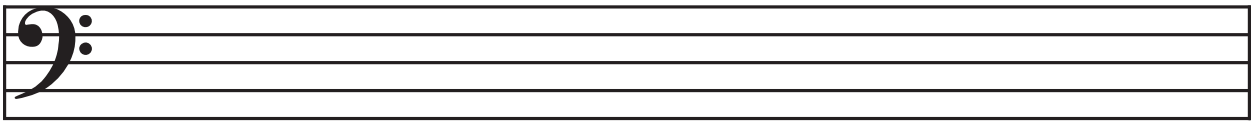

_____ _____ _____ _____ _____

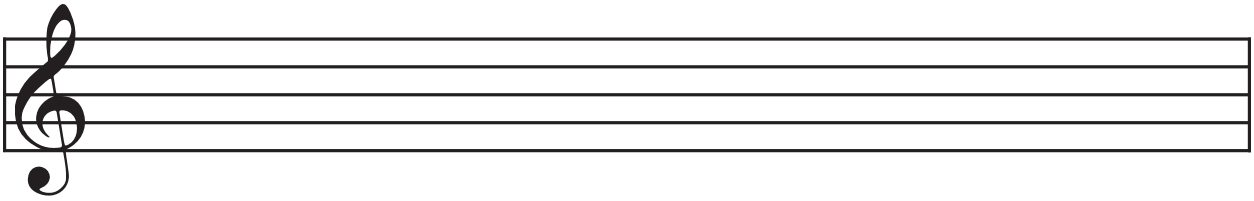

_____ _____ _____ _____ _____

3. What phrase do you use to remember the line notes on bass staff?

_____

PREP Notes, Ledger Lines & The Grand Staff

4.

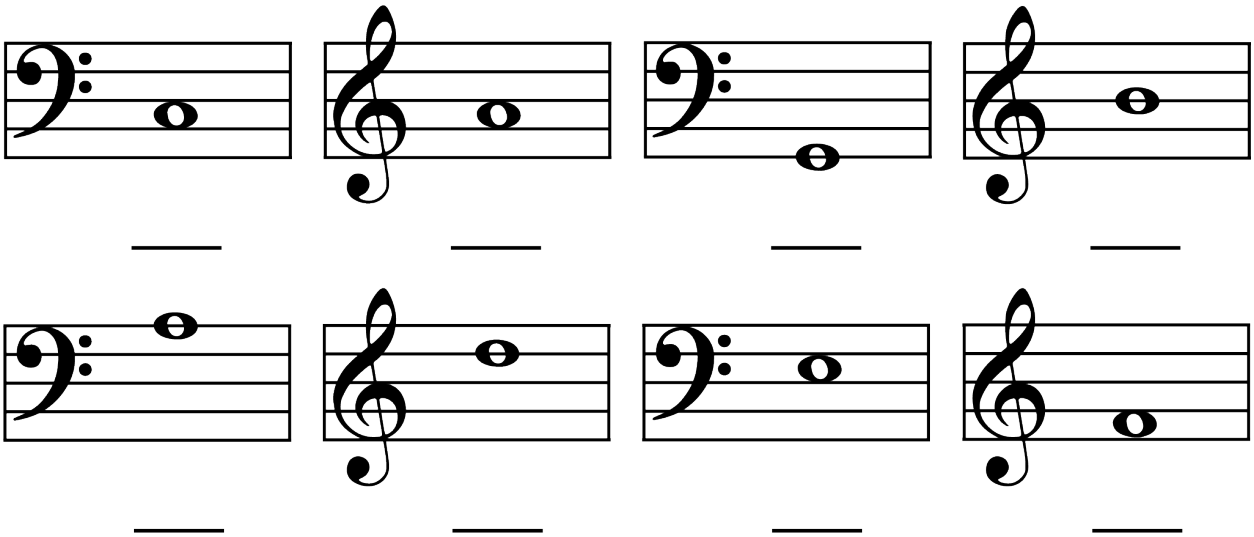

Name each note on staves below.

5.

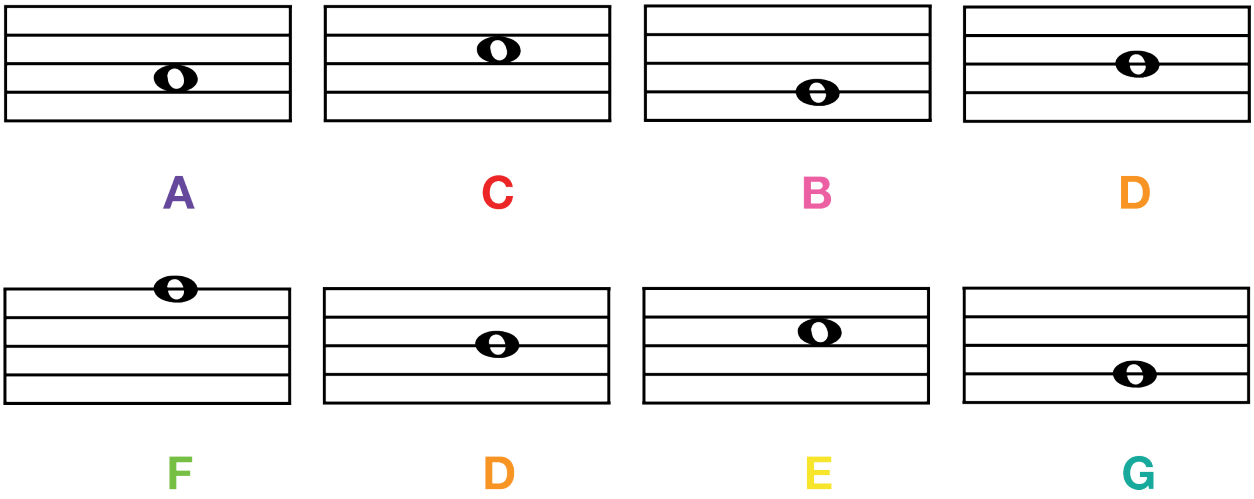

Add the correct clef to the notes on the staves below.

PREP Notes, Ledger Lines & The Grand Staff

6. Write the listed note on the staves. A B C D E F G

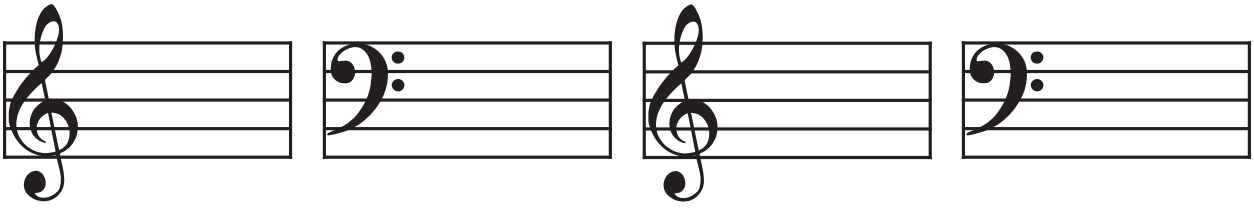

C G A D

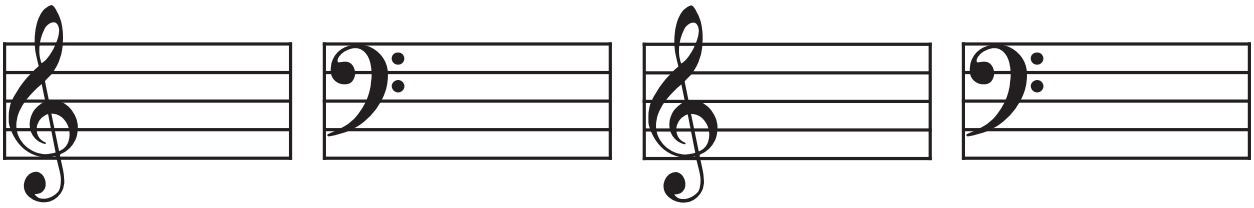

F B E A

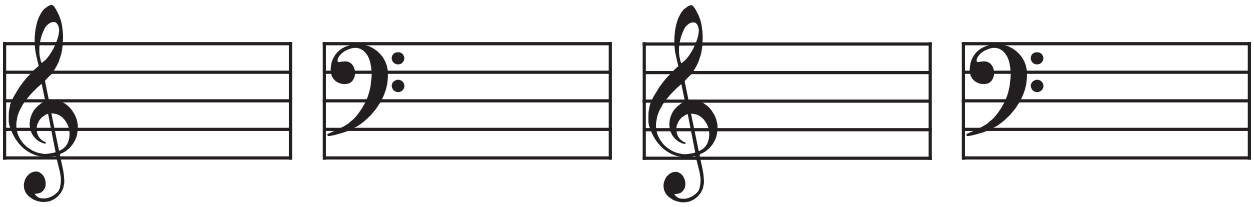

G A D F

7. Name these ledger line notes.

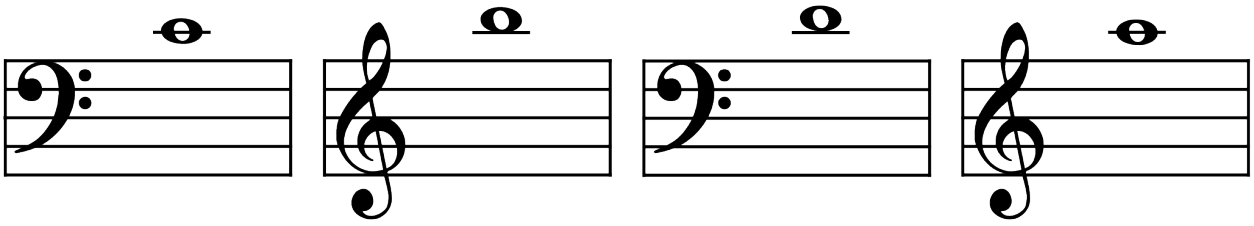

_____ _____ _____ _____

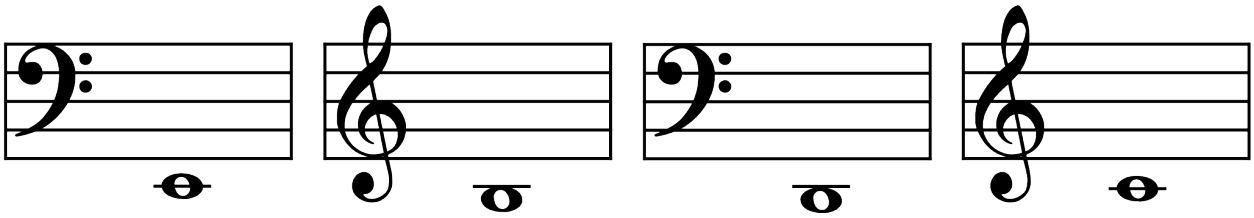

_____ _____ _____ _____

PREP Notes, Ledger Lines & The Grand Staff

8. Draw these notes above or below the staff. *(Hint: Don't forget to use ledger lines if you need them.)*

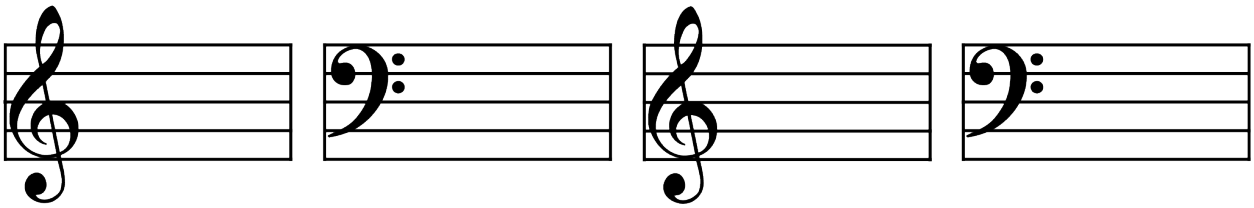

High **G** Low **F** Middle **B** Low **D**

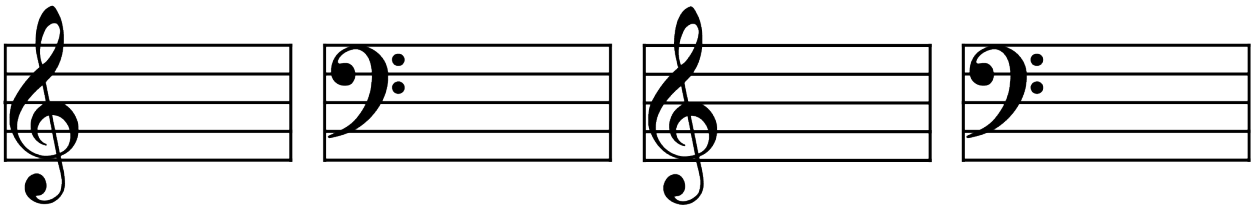

High **A** Low **E** Middle **D** Middle **B**

9.

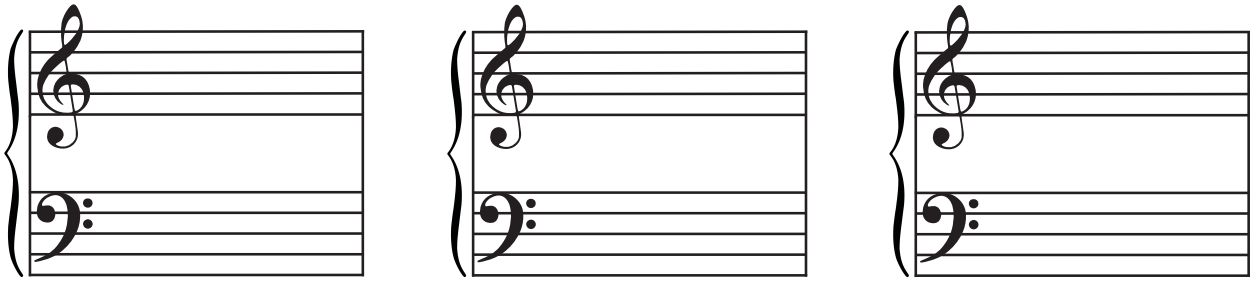

Write the listed note in at least 3 places on the grand staves below.

C **E** **A**

10. Notes on the grand staff meet at _____ _____.